17

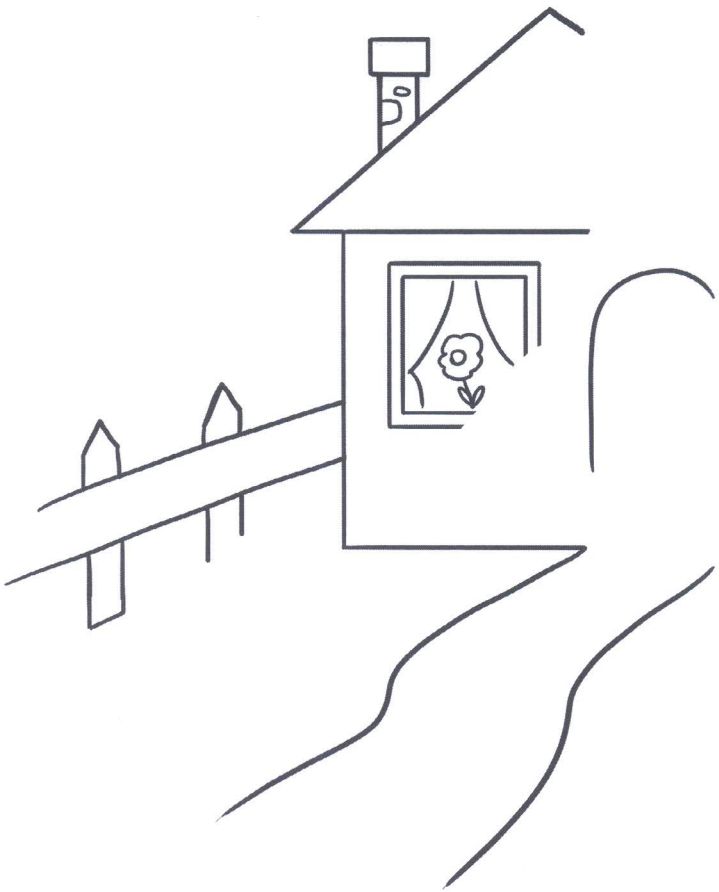

Completa il disegno.

17

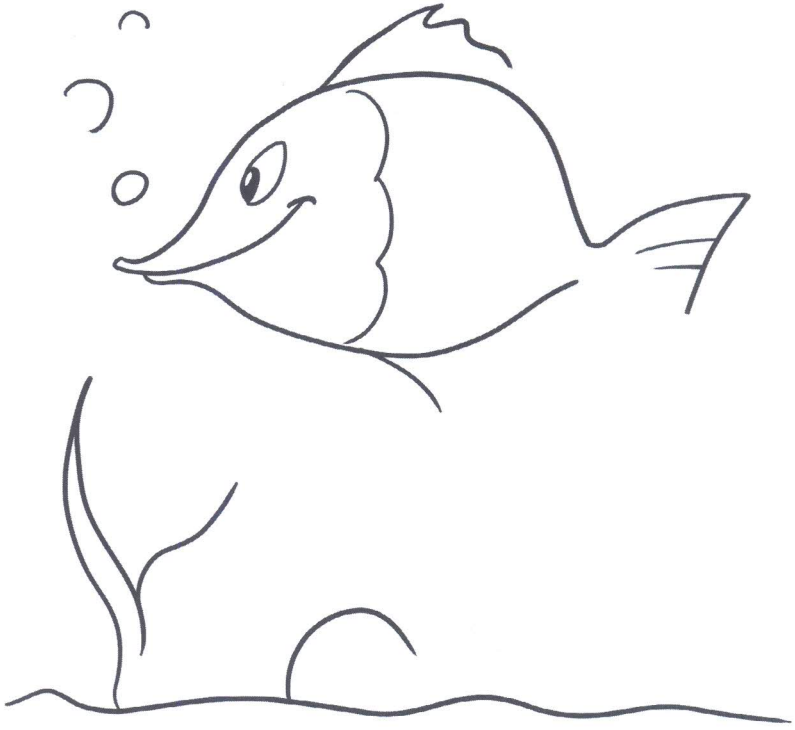

Completa il disegno.

18

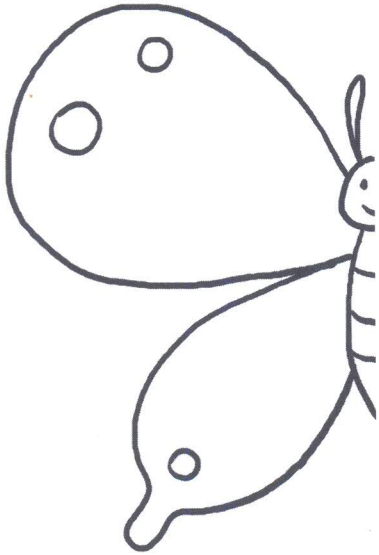

Disegna la metà mancante.

18

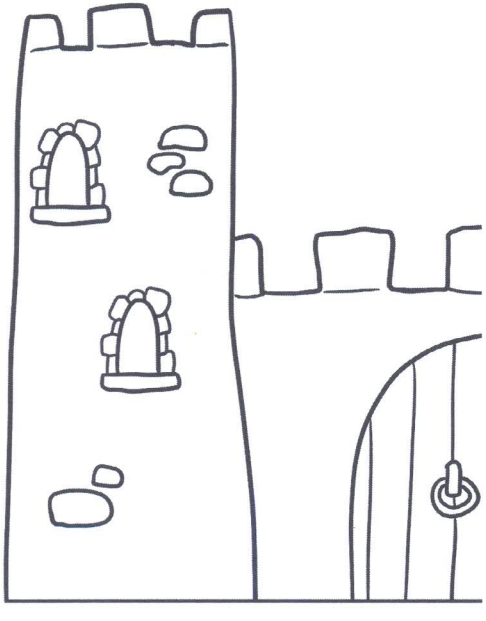

Disegna la metà mancante.